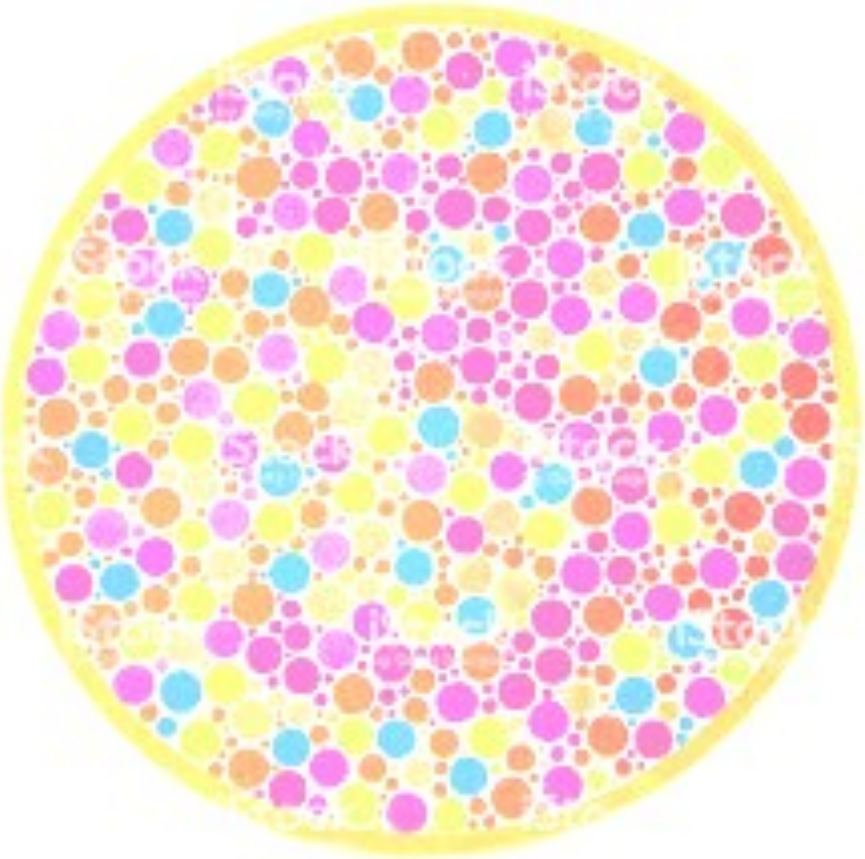

What number can you see?

#STEMGlasgow

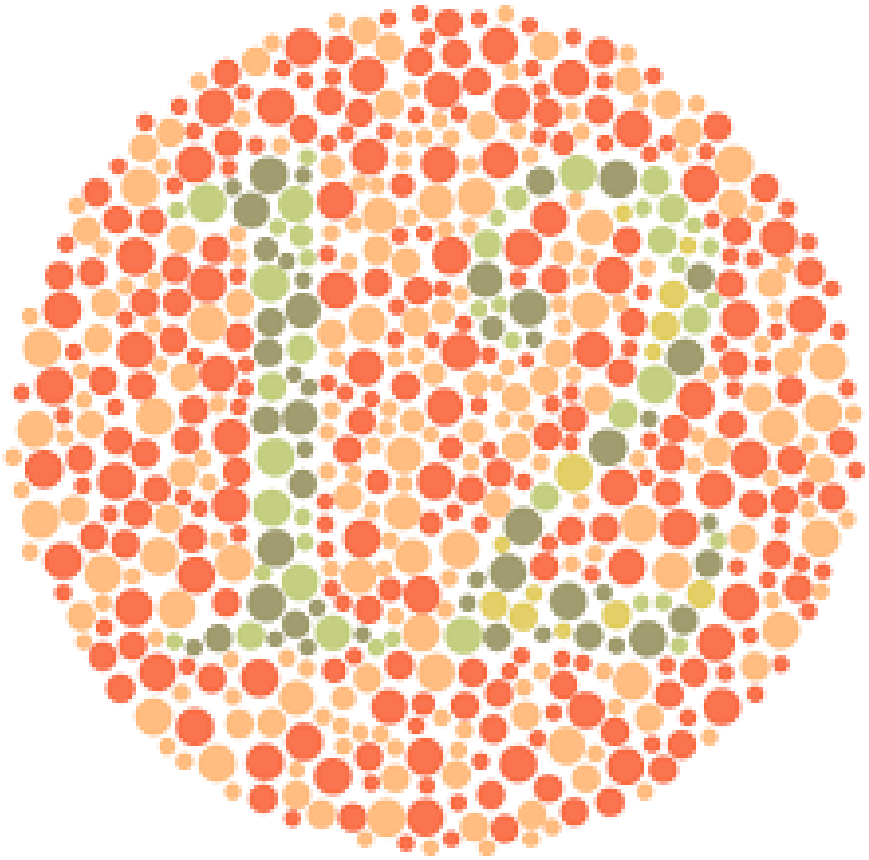

What number can you see?

#STEMGlasgow

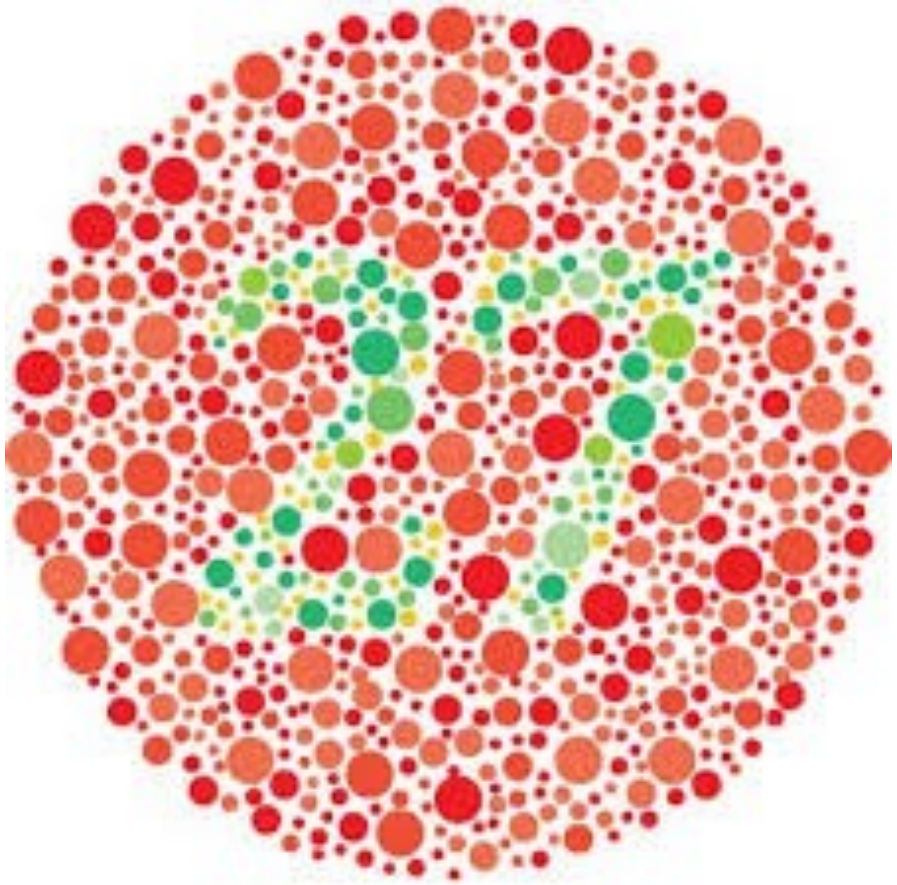

What number can you see?

#STEMGlasgow

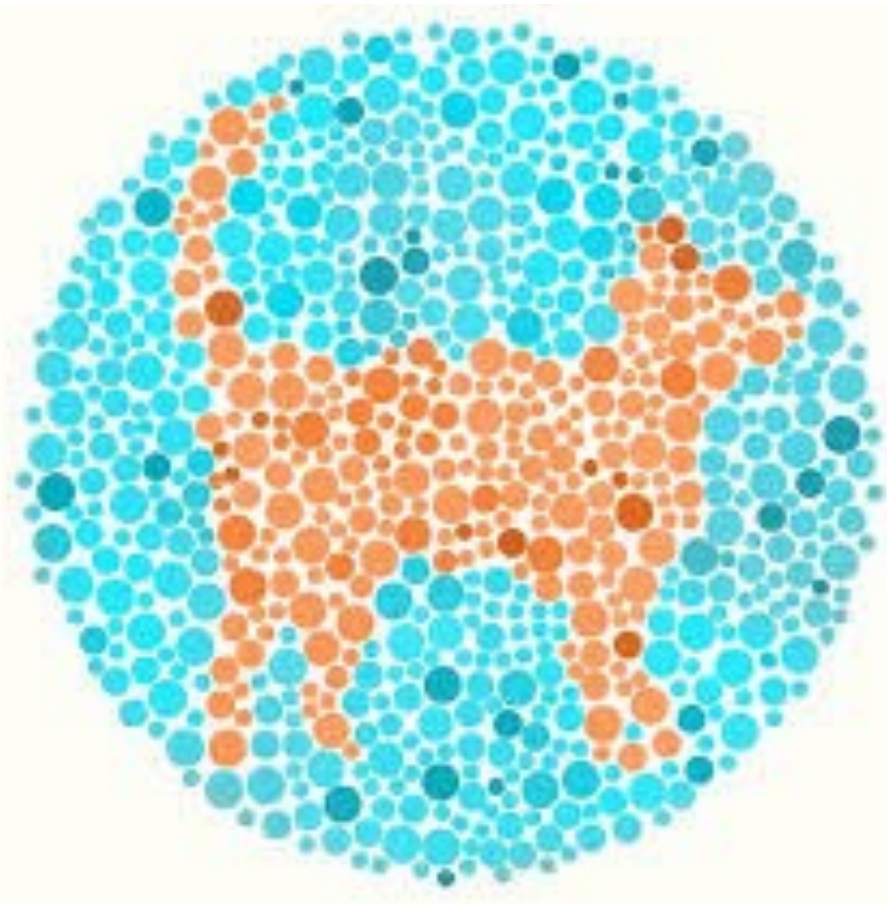

What picture can you see?

#STEMGlasgow

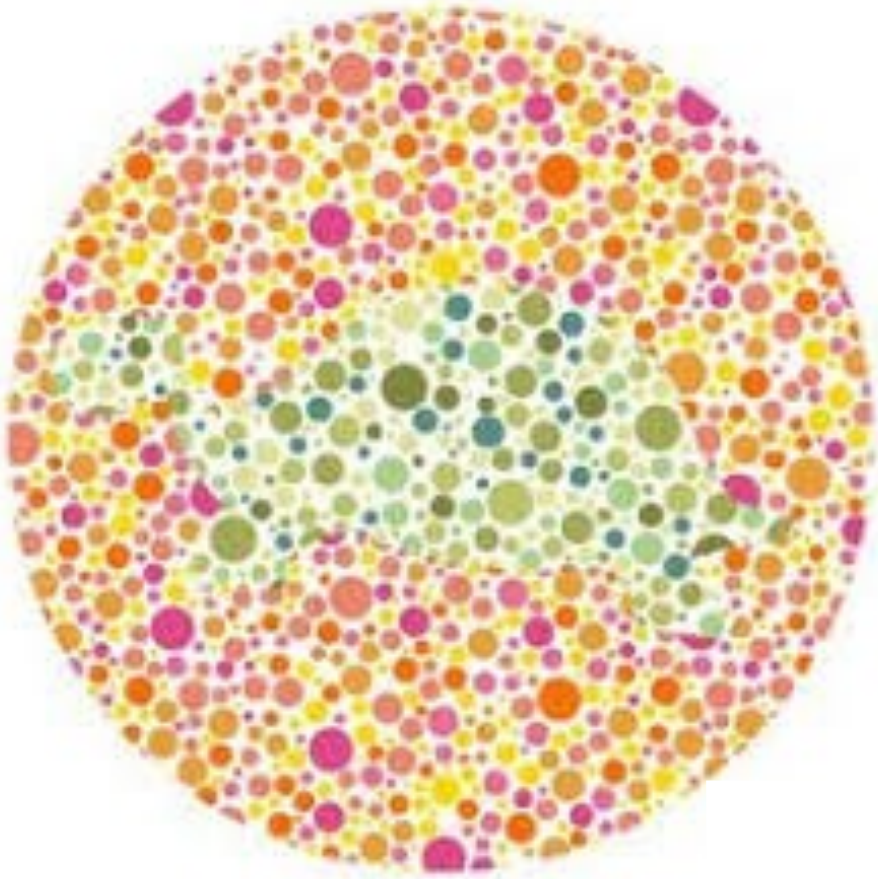

What picture can you see?

#STEMGlasgow

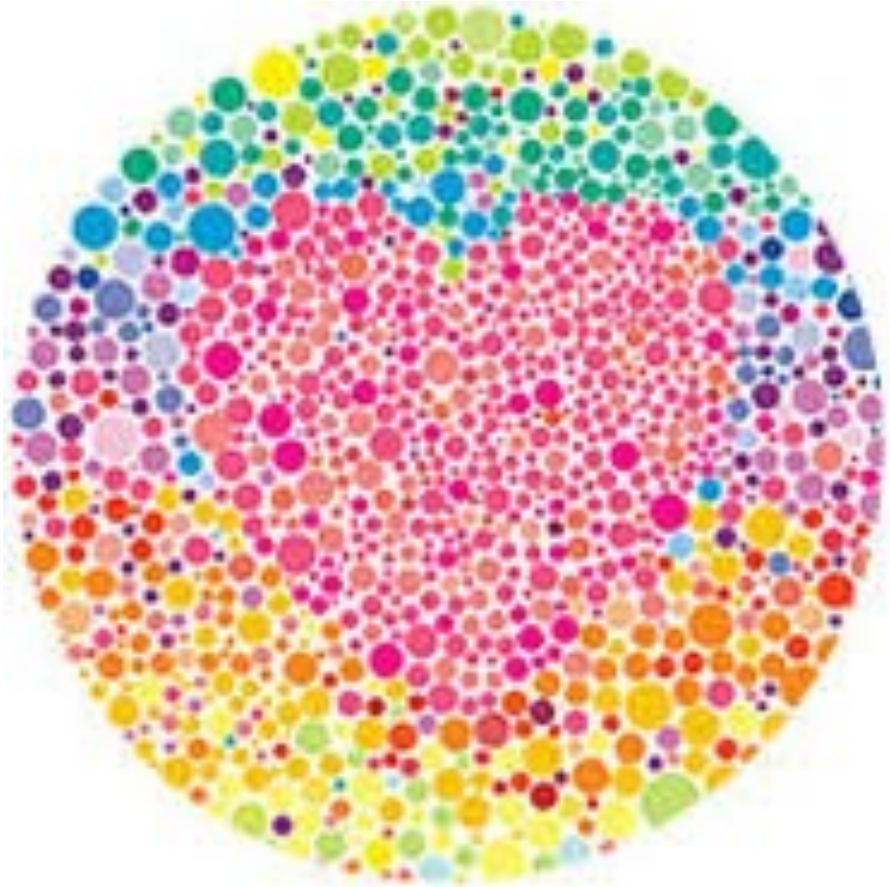

What picture can you see?

#STEMGlasgow

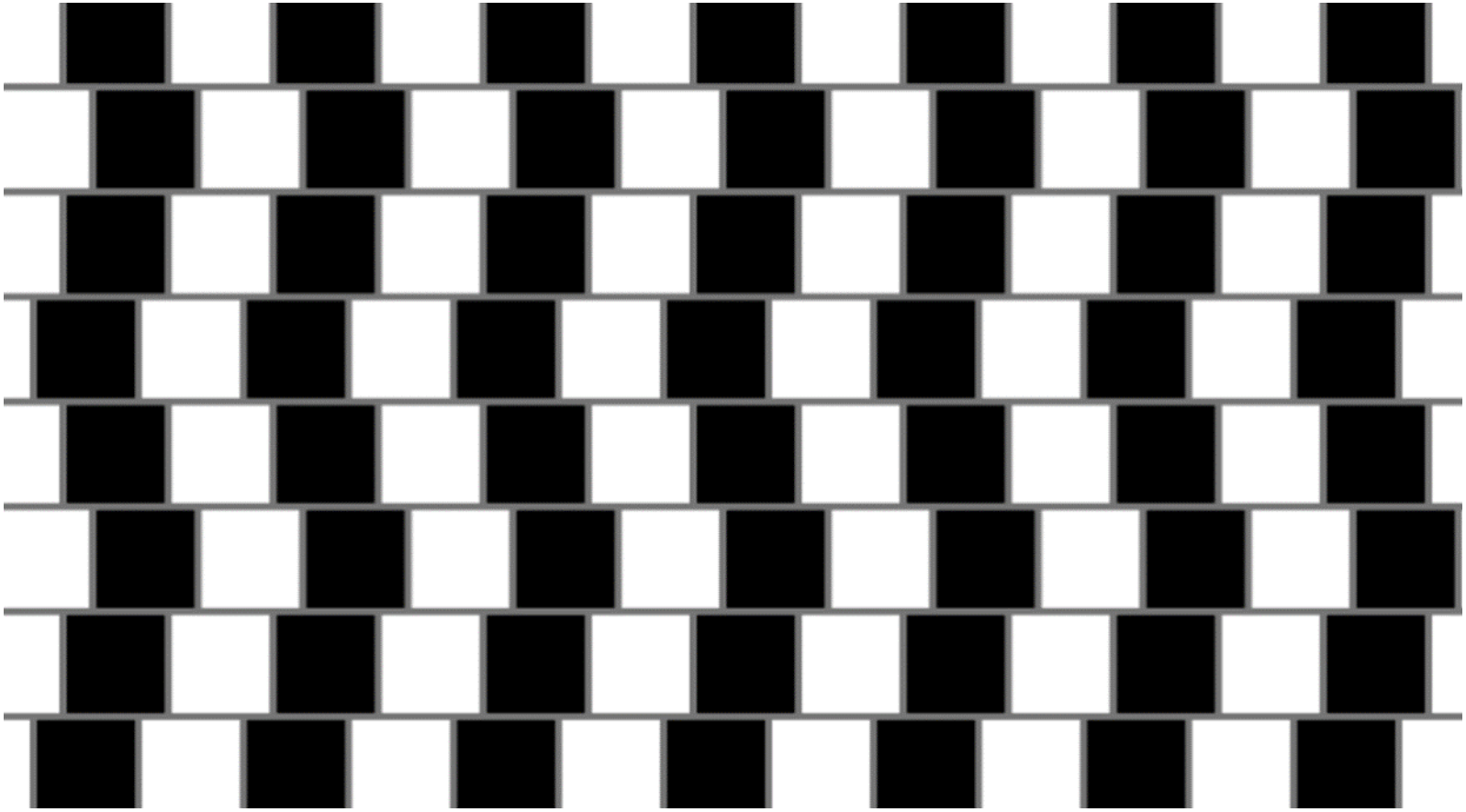

Are the horizontal lines parallel?

#STEMGlasgow

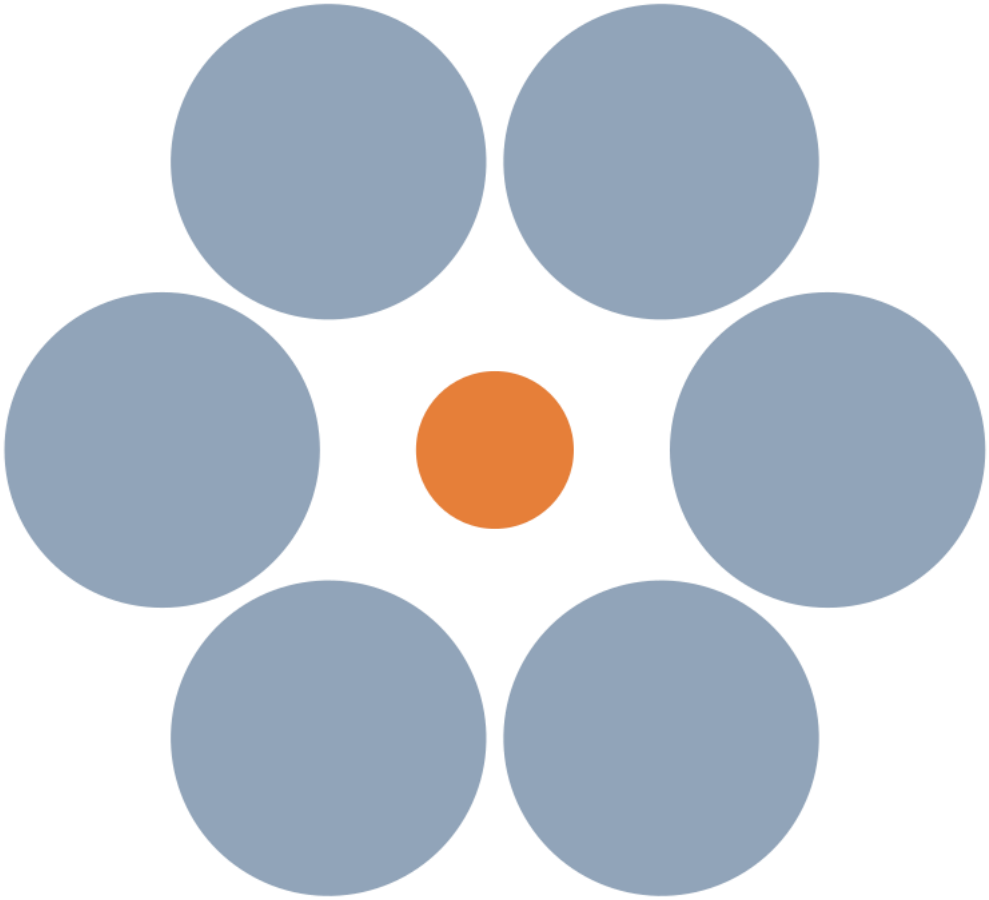

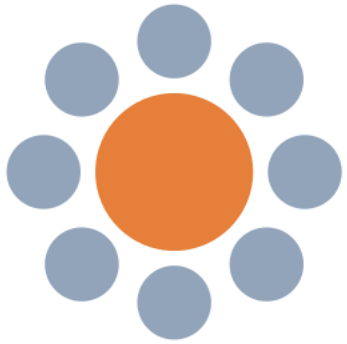

Which orange dot is larger?

#STEMGlasgow

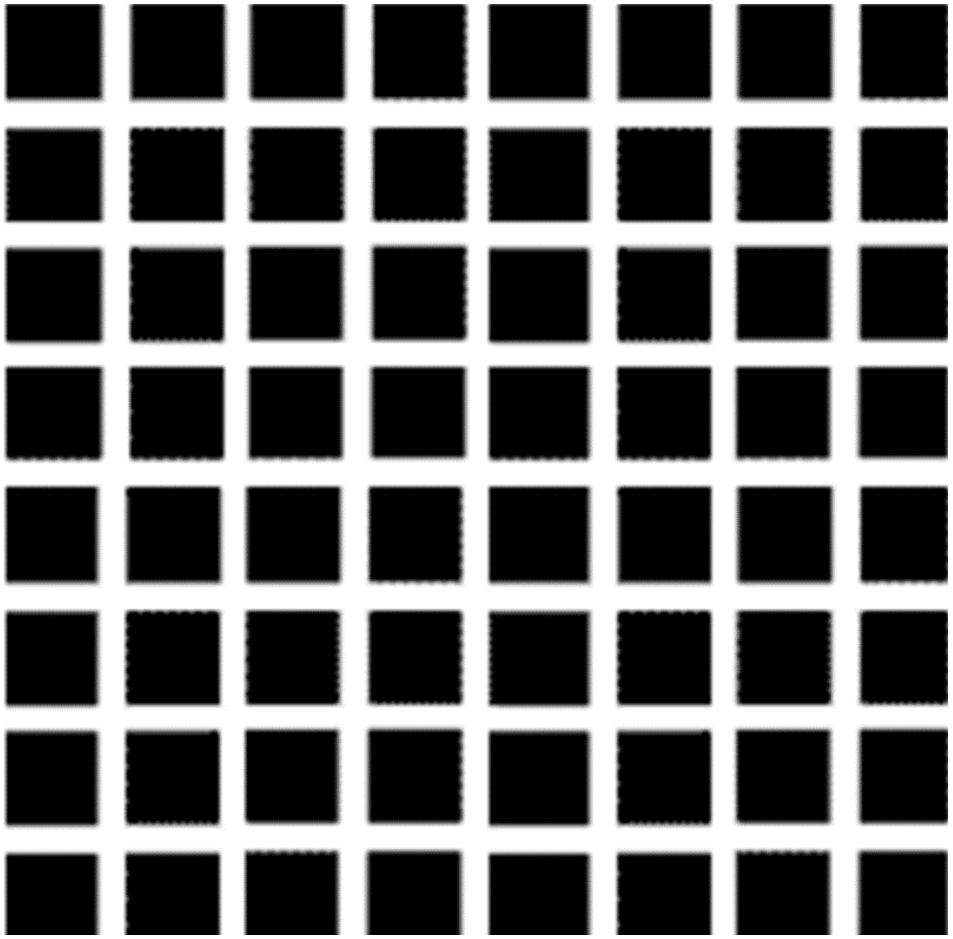

Do you see grey spots in between the black squares?

#STEMGlasgow

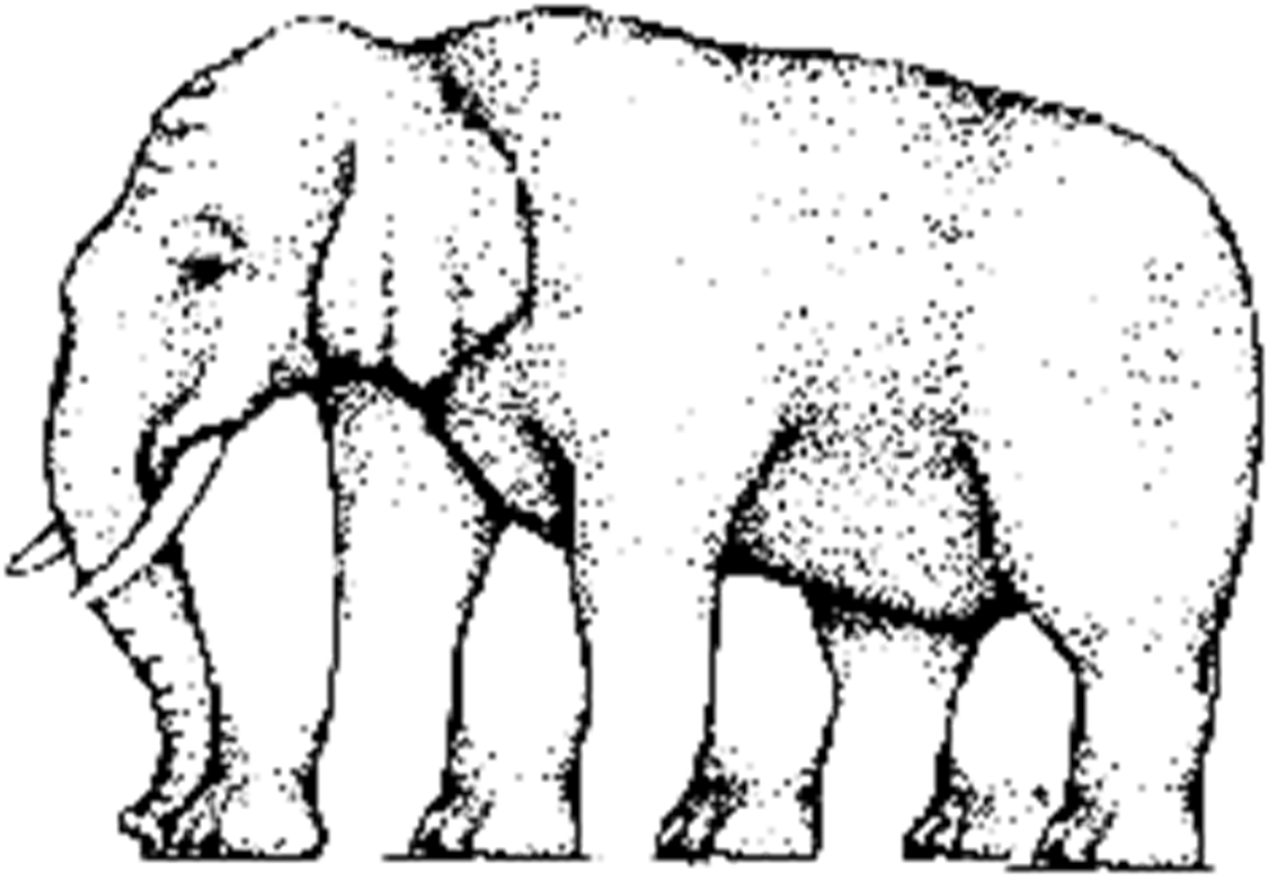

How many legs does the elephant have?

#STEMGlasgow

Are you sure it’s a spiral?

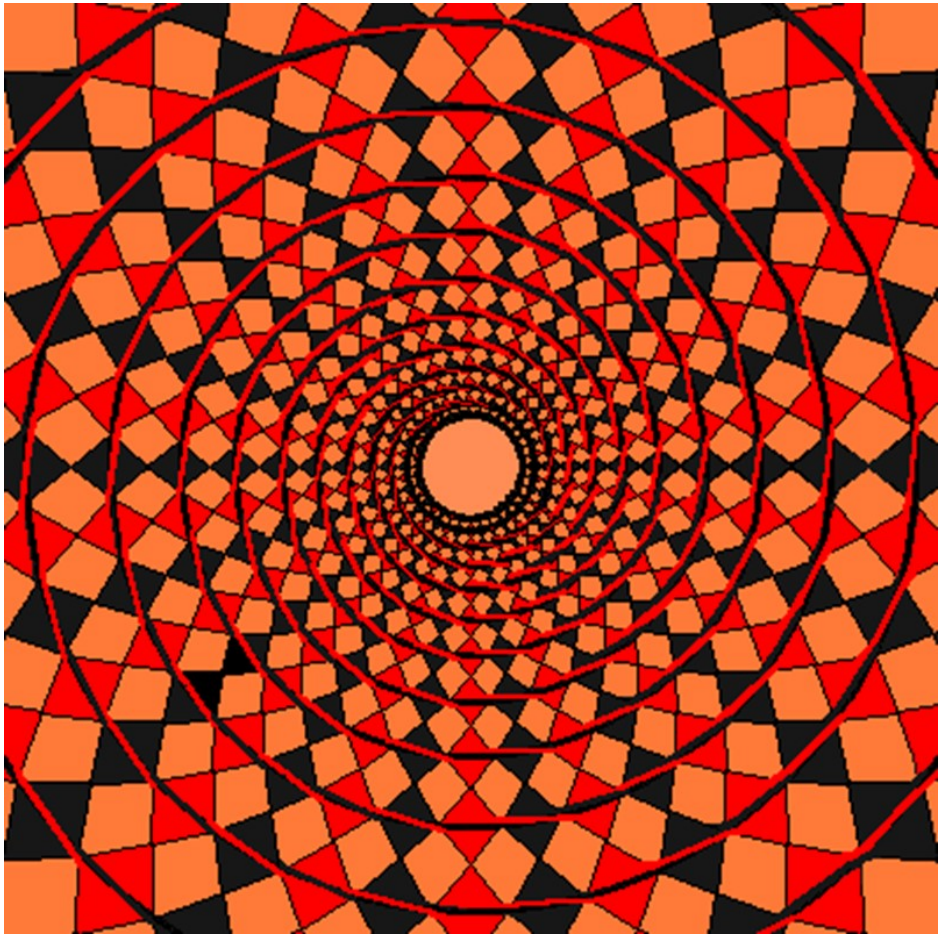

#STEMGlasgow

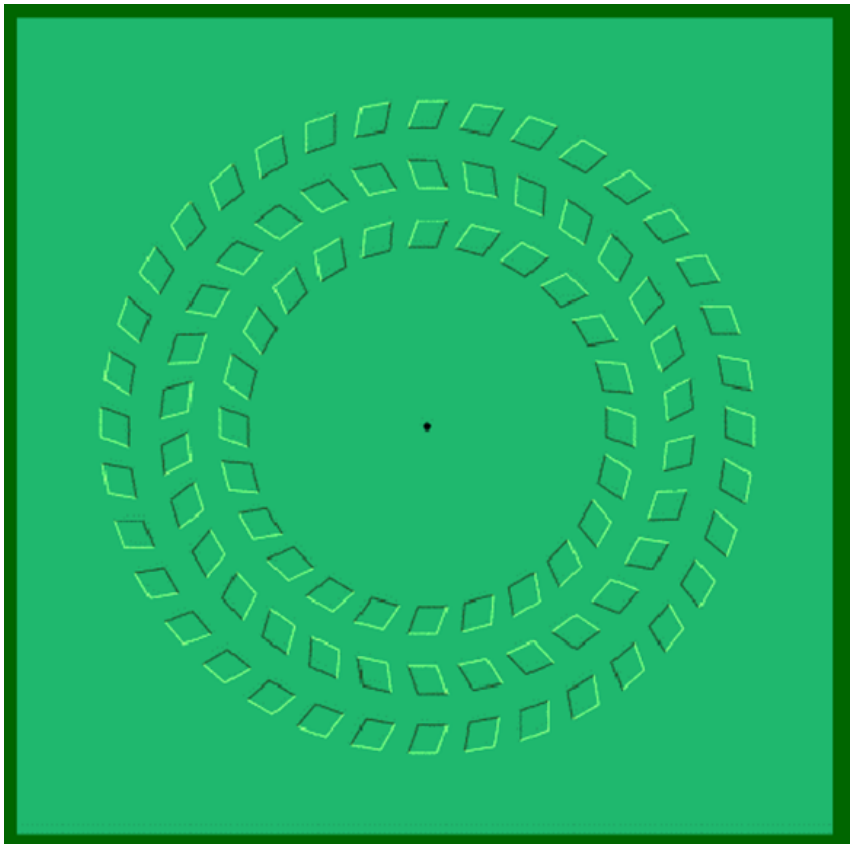

Stare at the dot in the centre of the circle. Move your head towards and away from the image.

#STEMGlasgow